Y1 – Spring – Block 1 – Step 8 – The number line to 20 Answers

Question	Answer
1	a) 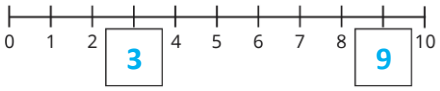 b) 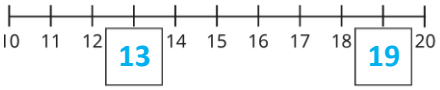 The ones digit of the numbers is the same.
2	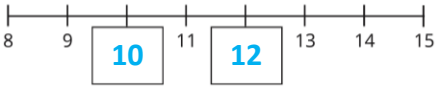
3	a) 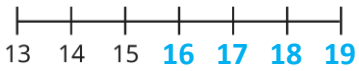 b) 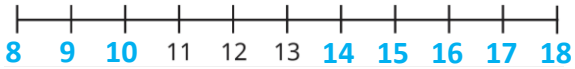 c) 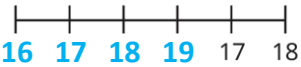 d) 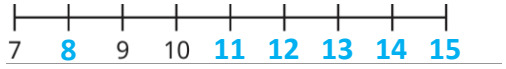
4	a), b) 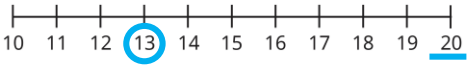
5	a) Tiny has assumed that the number line starts at 10 and ends at 20 b) 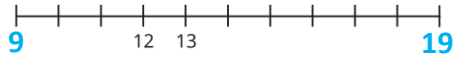