Solve problems with multiplication and division

1 Use the place value counters to complete the calculations.

a)

H	T	O
100 100	10 10 10 10	1
100 100	10 10 10 10	1
100 100	10 10 10 10	1

		2	4	1	
	×			3	

b)

×	10 10 10 10	1 1
10 10 10	100 100 100 100 100 100 100 100 100 100 100 100	10 10 10 10 10 10
1 1 1	10 10 10 10 10 10 10 10 10 10 10 10	1 1 1 1 1 1

			4	2	
	×		3	3	

c)

H	T	O
100 100 100 100	10 10	1 1 1 1 1 1

	3	4	2	6	

d)

Th	H	T	O
1,000 1,000 1,000 1,000 1,000	100 100	10	1 1 1 1 1 1 1 1 1

	4	5	2	1	9	

2 Pencils are packed in boxes of 6

There are 735 pencils.

a) How many full boxes can be made?

b) How many pencils will be left over?

3 259 people are attending an event.

Each table can seat 8 people.

a) How many tables are needed to seat everyone?

b) How many empty seats will there be on the final table?

4 A multipack of water contains 6 bottles of water.

A box holds 3 multipacks of water.

A shop orders 24 boxes of water.

How many bottles of water have they ordered?

Compare methods with a partner.

© White Rose Maths 2022

5

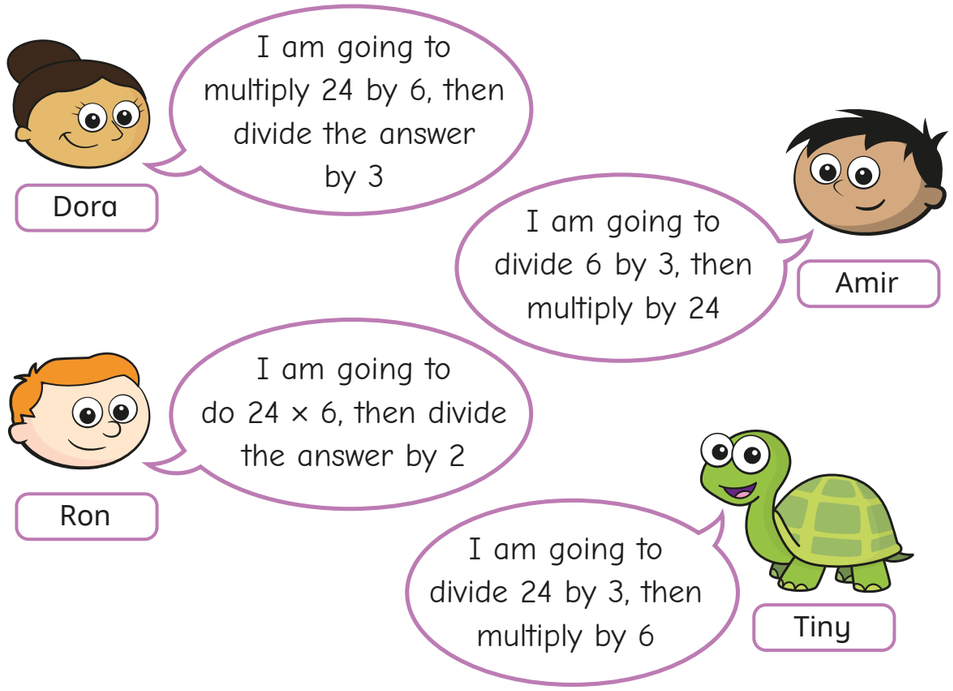

A packet of stickers contains 24 stickers.

Ron buys 6 packets of stickers.

He shares the stickers between himself and his two friends.

How many stickers do they each get?

a) Whose method does not work? _____

What mistake have they made?

_____

_____

b) What is the correct answer?

[ ]

Whose method do you prefer? _____

Talk about it with a partner.

6 White Rose Books sells notebooks in packs of 5

The Maltings Book Company sells notebooks in packs of 8

A school needs 243 notebooks for all its pupils.

a) How many packs would the school need to buy from each shop?

White Rose Books [ ] packs

Maltings Book Company [ ] packs

b)

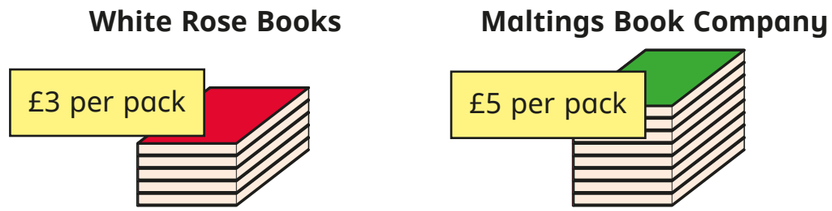

At which shop is it cheaper for the school to buy the packs of books they need?

_____

How much cheaper? £ [ ]

© White Rose Maths 2022