Link multiplication and division

1 Write two multiplication and two division facts shown by each array.

a)

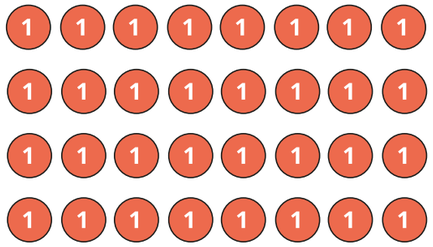

☐ × ☐ = ☐ ☐ ÷ ☐ = ☐

☐ × ☐ = ☐ ☐ ÷ ☐ = ☐

b)

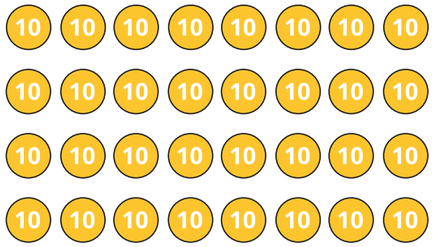

☐ × ☐ = ☐ ☐ ÷ ☐ = ☐

☐ × ☐ = ☐ ☐ ÷ ☐ = ☐

What is the same about the arrays?

What is different?

Talk about it with a partner.

2 Write two multiplications and two divisions shown by each picture.

a)

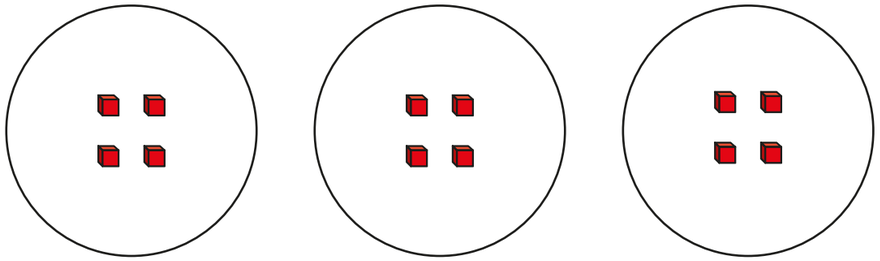

☐ × ☐ = ☐ ☐ ÷ ☐ = ☐

☐ × ☐ = ☐ ☐ ÷ ☐ = ☐

b)

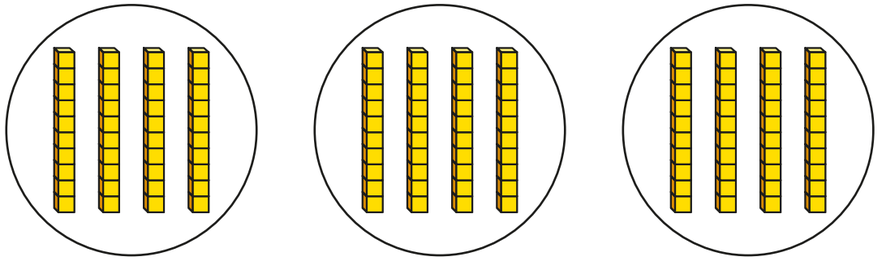

☐ × ☐ = ☐ ☐ ÷ ☐ = ☐

☐ × ☐ = ☐ ☐ ÷ ☐ = ☐

3

6 × 4 = 24 24 ÷ 4 = 6

Use the facts to complete the number sentences.

a) 6 × 40 = ☐

b) 60 × 4 = ☐

c) 240 ÷ 4 = ☐

d) 240 ÷ 40 = ☐

© White Rose Maths 2022

4 Complete the sentences.

a) 8 ones ÷ 2 = ☐ ones

8 tens ÷ 2 = ☐ tens

80 ÷ 2 = ☐

b) 8 ones ÷ 4 = ☐ ones

8 tens ÷ 4 = ☐ tens

80 ÷ 4 = ☐

c) 9 ones ÷ 3 = ☐ ones

9 tens ÷ 3 = ☐ tens

90 ÷ 3 = ☐

d) 10 ones ÷ 10 = ☐ one

10 tens ÷ 10 = ☐ ten

100 ÷ 10 = ☐

5 Fill in the missing numbers.

a) 3 × ☐ = 90

b) 8 × ☐ = 240

c) ☐ × 5 = 150

d) ☐ × 20 = 160

e) 360 = 6 × ☐

f) 280 = ☐ × 40

6

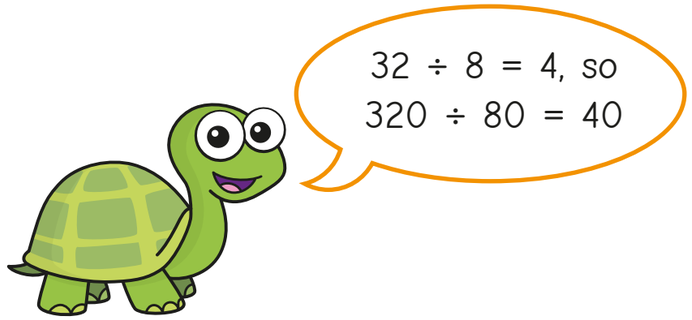

Do you agree with Tiny? _____

Explain your answer.

7 Write <, > or = to compare the calculations.

a) 3 × 40 ◯ 30 × 4

b) 80 ÷ 4 ◯ 80 ÷ 5

c) 90 ÷ 30 ◯ 90 ÷ 3

d) 30 × 6 ◯ 30 ÷ 6

e) 5 × 30 ◯ 4 × 60

f) 2 × 70 ◯ 240 ÷ 3

8 48 buttons fill 4 boxes.

How many boxes do 480 buttons fill?

☐

9 It costs £240 for 6 tickets to the zoo.

How much does 1 ticket cost?

£ ☐

10 The mass of 10 cookies is 240 g.

The mass of 20 sweets is 100 g.

What is the total mass of 2 cookies and 3 sweets?

☐ g

© White Rose Maths 2022